Name: _____ Mixed Numbers

How Much Pizza?

Tell how much pizza is left. Write your answers as mixed numbers.

a.

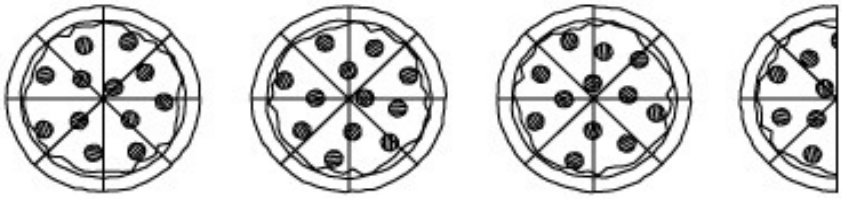

_____

b.

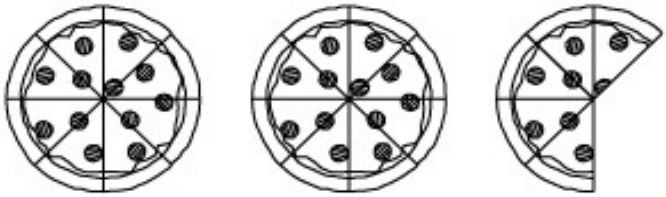

_____

c.

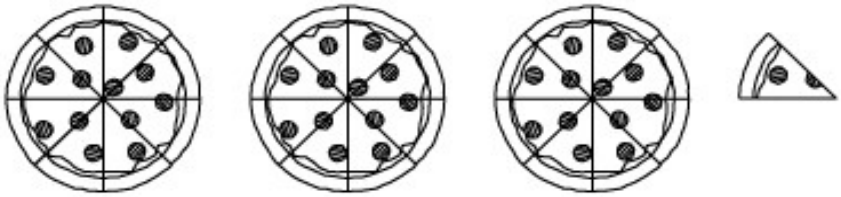

_____

d.

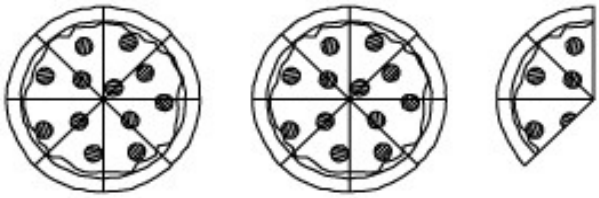

_____

e.

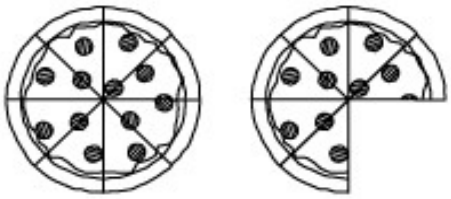

_____

f.

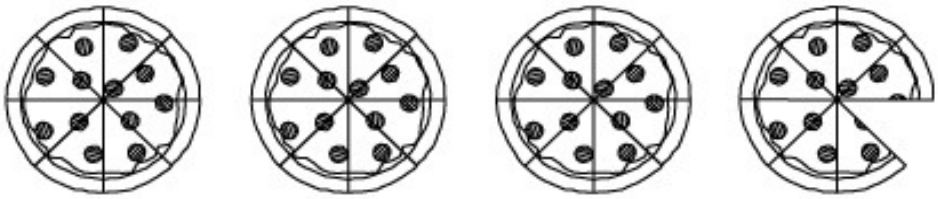

_____

ANSWER KEY

a. 3 4/8

b. 2 5/8

c. 3 1/8

d. 2 3/8

e. 1 6/8

f. 3 7/8